Kindergarten

Pre-Assessment Unit 7: Measurement and Time

Name: _____

PRE-ASSESSMENT UNIT 7: MEASUREMENT & TIME

CCSS: K.MD.A.1, K.MD.A.1, K.MD.B.3

TEKS: K.6 A, B, K.8 A-C

Circle the item that is shortest.

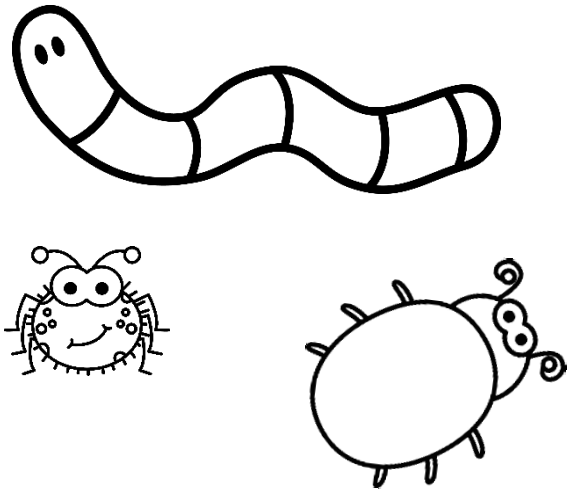

Circle the item that is longest.

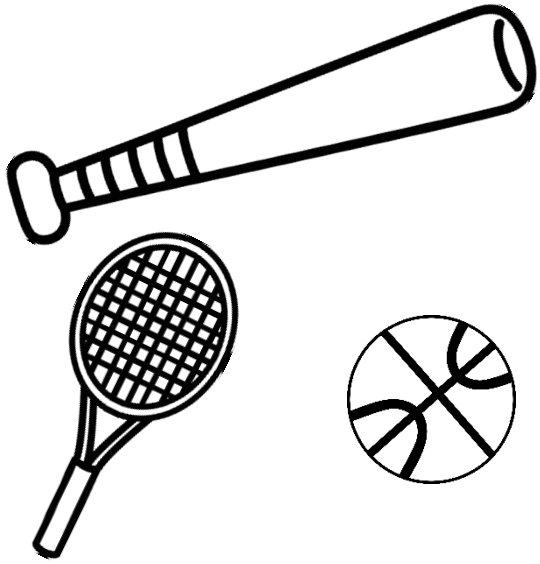

Measure the lines. Write the number of cubes on the lines.

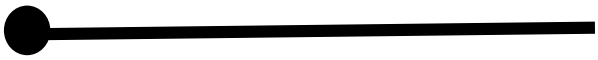

_____

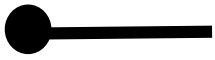

_____

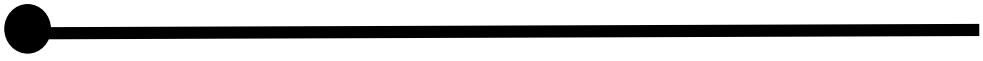

_____

©2016ReaganTunstall

PRE-ASSESSMENT UNIT 7: MEASUREMENT & TIME

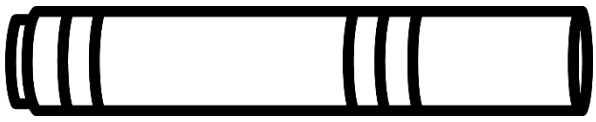

Measure the marker with cubes.
Circle the number.

2 3 4

Color the one that is heavier.

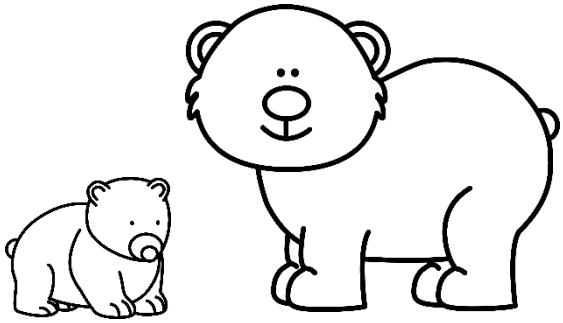

Color the one that holds the least.

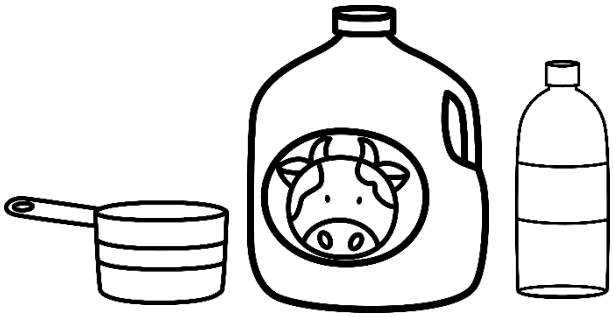

Color the one that is taller.

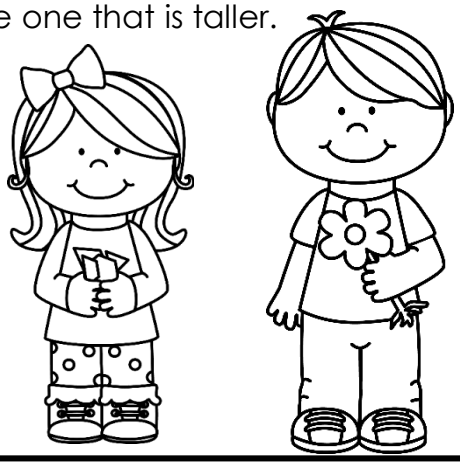

Color the time.

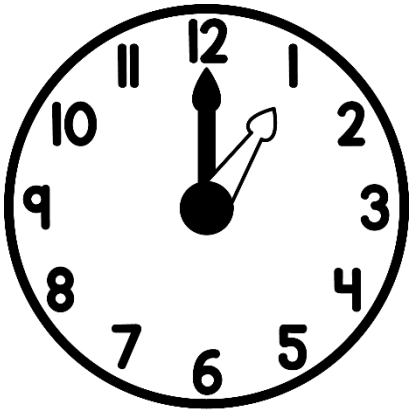

12:00

1:00

11:00

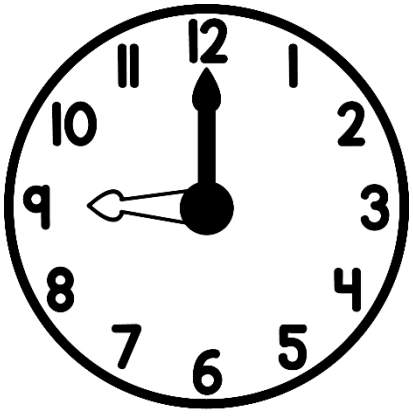

Color the time.

6:00

12:00

9:00

©2016ReaganTunstall

Kindergarten

Post-Assessment Unit 7: Measurement and Time

Name: _____

POST-ASSESSMENT UNIT 7: MEASUREMENT & TIME

CCSS: K.MD.A.1, K.MD.A.1, K.MD.B.3

TEKS: K.6 A, B, K.8 A-C

Circle the item that is longest.

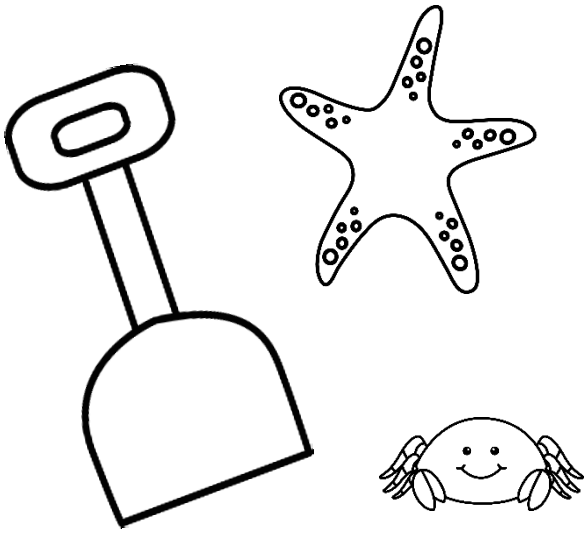

Circle the item that is shortest.

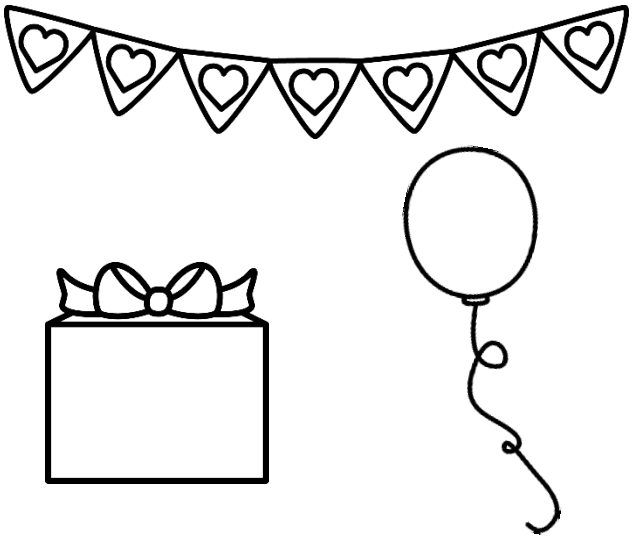

Measure the lines. Write the number of cubes on the lines.

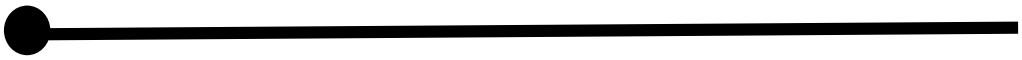

_____

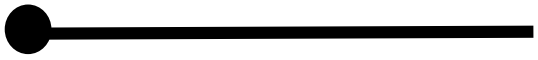

_____

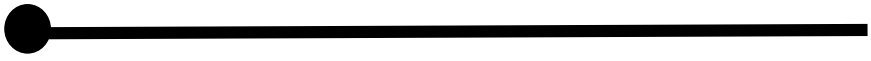

_____

©2016ReaganTunstall

POST-ASSESSMENT UNIT 7: MEASUREMENT & TIME

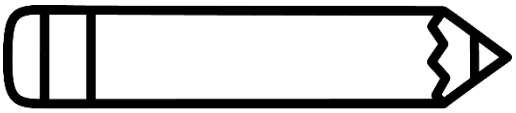

Measure the pencil with cubes. Circle the number.

2 3 4

Color the one that is heavier.

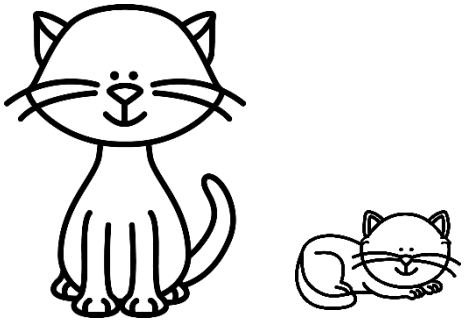

Color the one that holds the most.

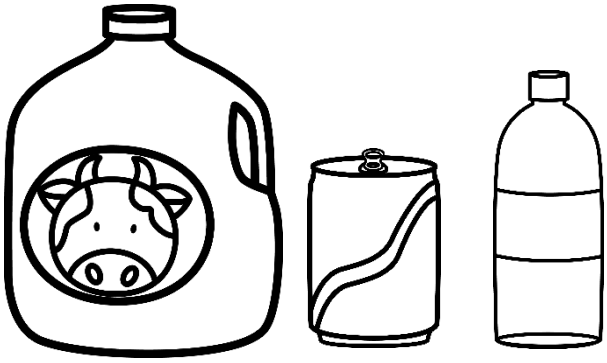

Color the one that is shorter.

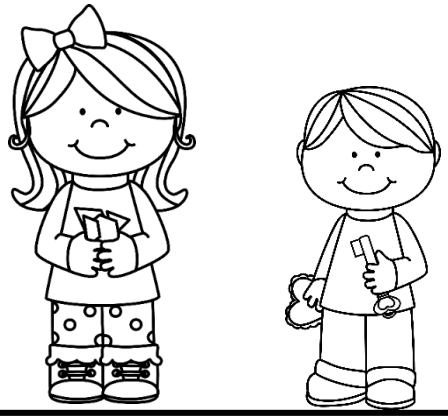

Color the time.

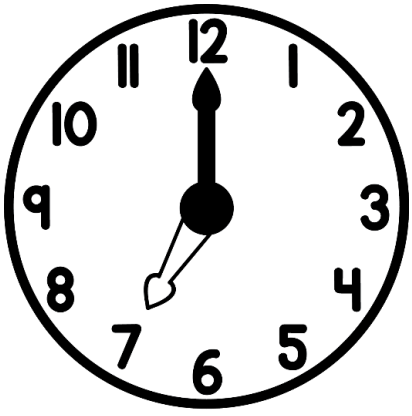

7:00

8:00

9:00

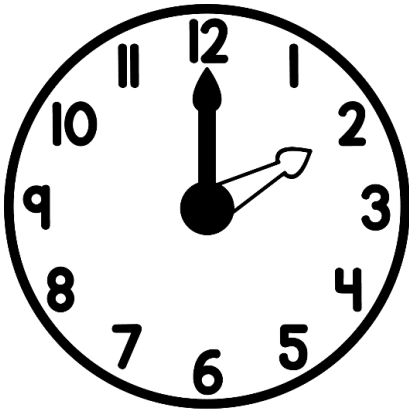

Color the time.

1:00

2:00

3:00

©2016ReaganTunstall

Kindergarten

Pre-Assessment Unit 7: Measurement and Time

Name: _____

PRE-ASSESSMENT UNIT 7: MEASUREMENT & TIME

CCSS: K.MD.A.1, K.MD.A.2

TEKS: K.7 A, B

Circle the item that is shortest.

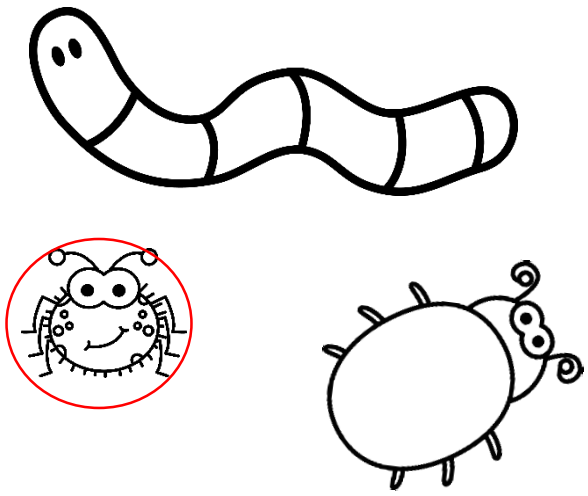

Circle the item that is longest.

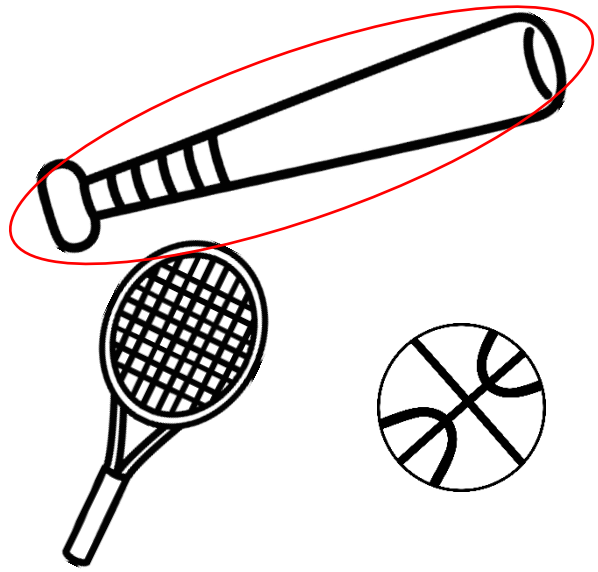

Measure the lines. Write the number of cubes on the lines.

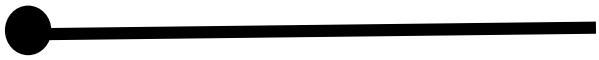

3

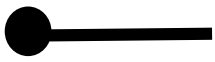

1

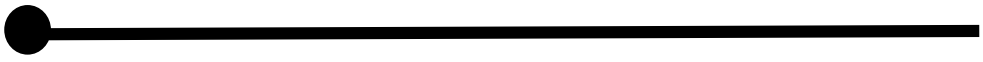

5

©2016ReaganTunstall

PRE-ASSESSMENT UNIT 7: MEASUREMENT & TIME

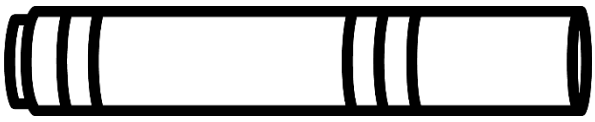

Measure the marker with cubes.
Circle the number.

CCSS: K.MD.A.1, K.MD.A.2 TEKS: K.7 A, B

2 3 4

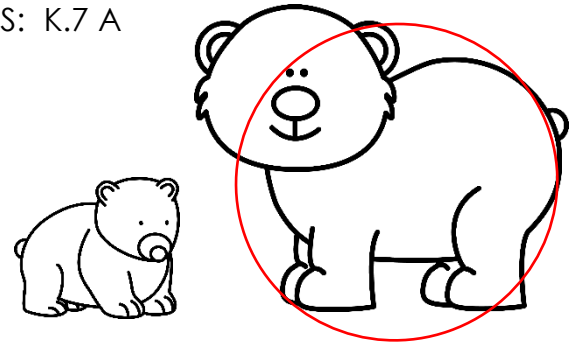

Color the one that is heavier.
CCSS: K.MD.A.1
TEKS: K.7 A

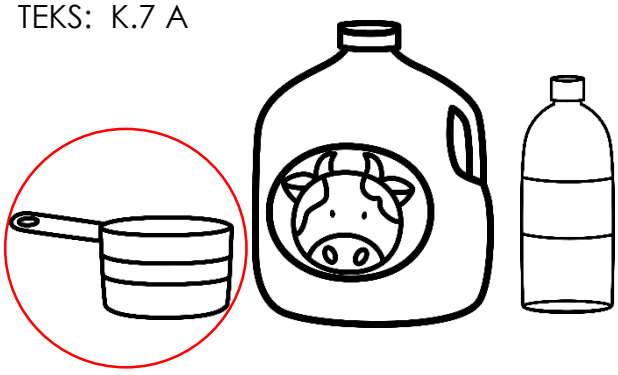

Color the one that holds the least.
CCSS: K.MD.A.1
TEKS: K.7 A

Color the one that is taller.
CCSS:
K.MD.A.1
TEKS:
K.7A

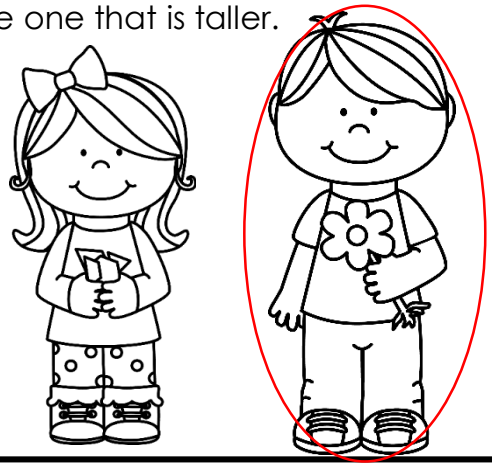

Color the time.

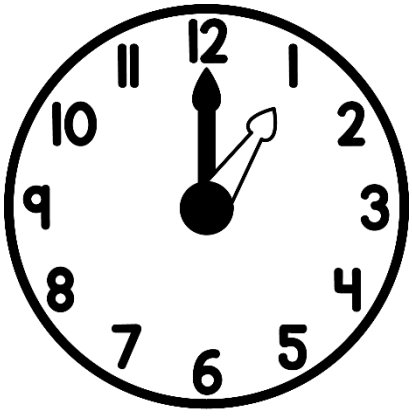

12:00

1:00

11:00

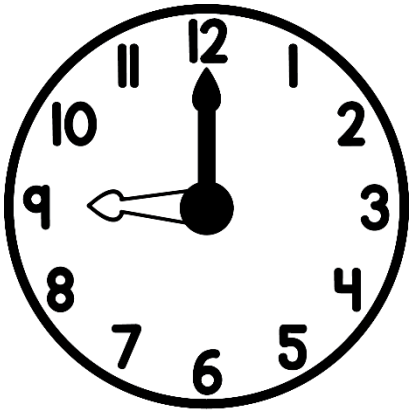

Color the time.

6:00

12:00

9:00

©2016ReaganTunstall

Kindergarten

Post-Assessment Unit 7: Measurement and Time

Name: _____

POST-ASSESSMENT UNIT 7: MEASUREMENT & TIME

CCSS: K.MD.A.1, K.MD.A.2, K.MD.B.3

TEKS: K.7 A, B, K.8 A-C

Circle the item that is longest.

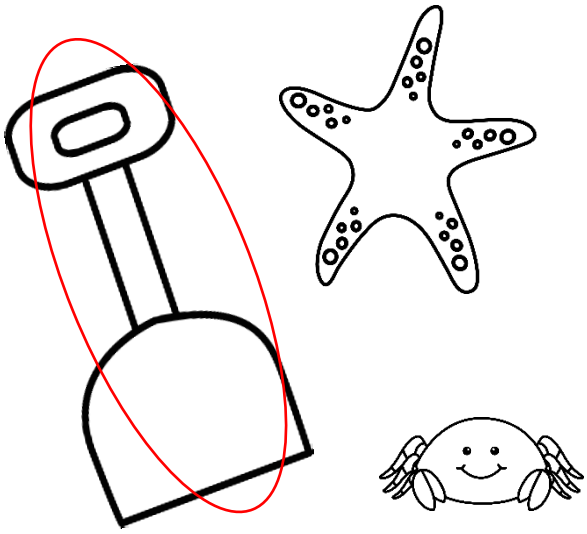

Circle the item that is shortest.

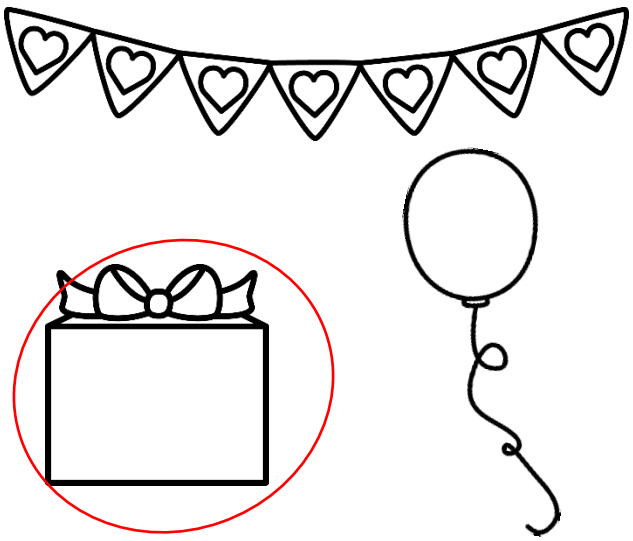

Measure the lines. Write the number of cubes on the lines.

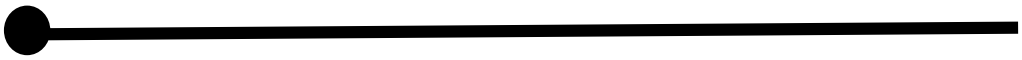

5

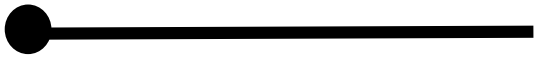

2

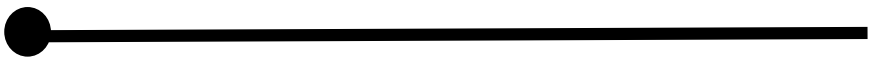

4

©2016ReaganTunstall

POST-ASSESSMENT UNIT 7: MEASUREMENT & TIME

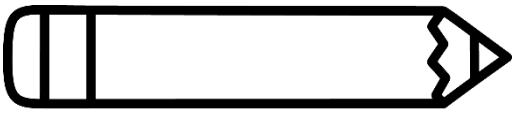

Measure the pencil with cubes.
Circle the number.

CCSS: K.MD.A.1, K.MD.A.2 TEKS: K.7 A, B

2 3 4

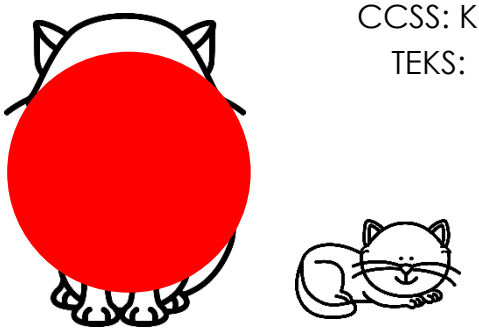

Color the one that is heavier.

CCSS: K.MD.A.1
TEKS: K.7 A

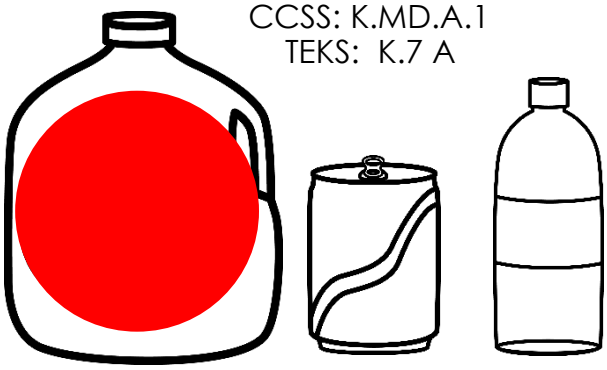

Color the one that holds the most.

CCSS: K.MD.A.1
TEKS: K.7 A

Color the one that is shorter.

CCSS:
K.MD.A.1
TEKS:
K.7A

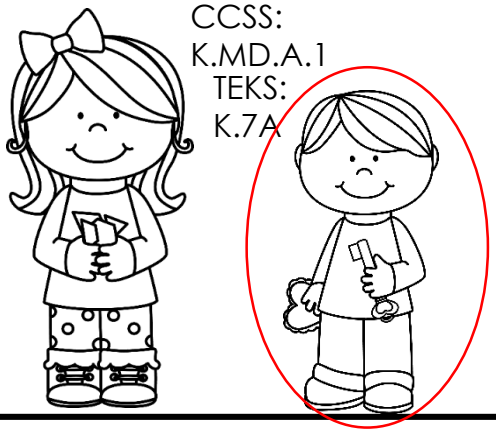

Color the time.

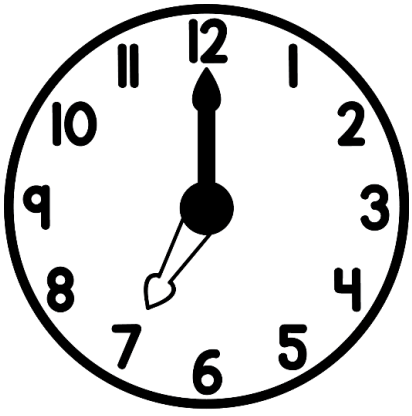

7:00

8:00

9:00

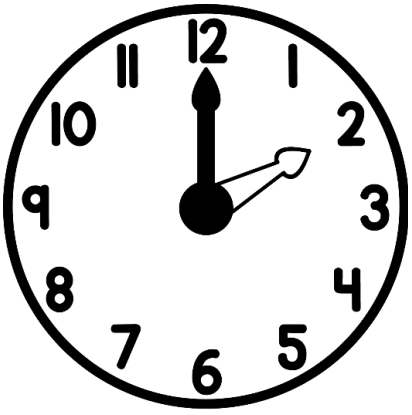

Color the time.

1:00

2:00

3:00

©2016ReaganTunstall