Name _____

1.

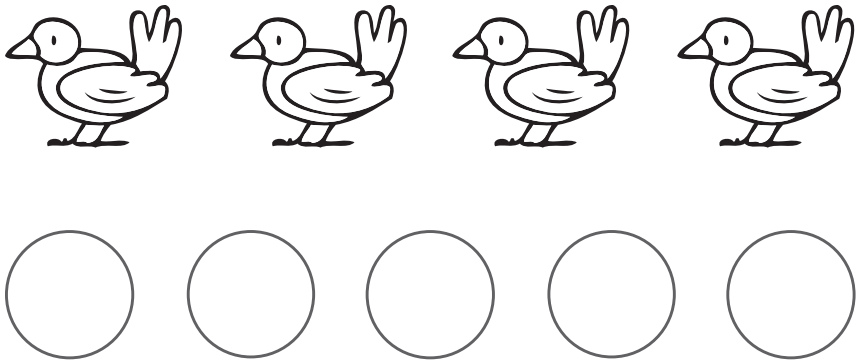

2.

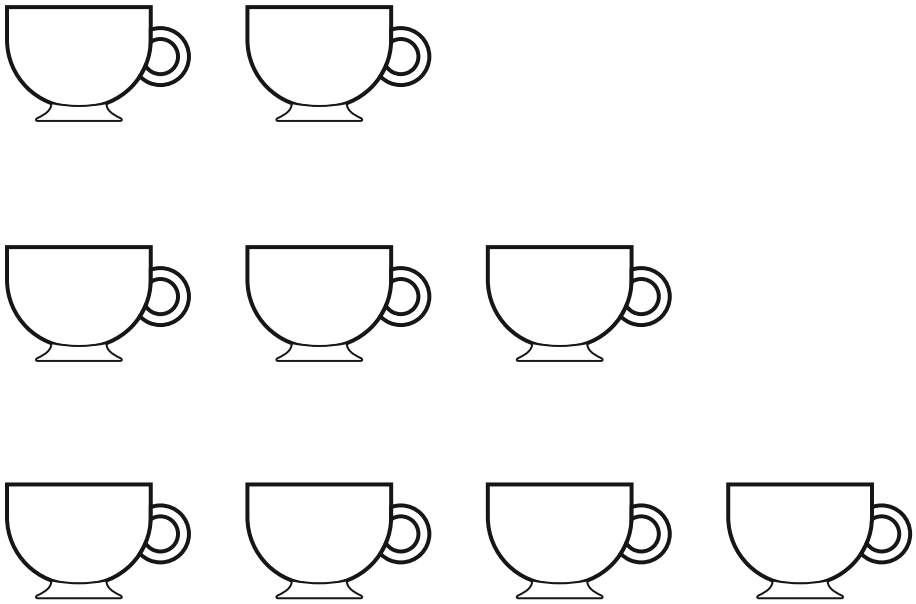

Directions

1. Look at the birds. Cindy has this many birds. How many birds does Cindy have? Color the circles to show how many. **2.** Jenna has three cups. Circle how many cups Jenna has.

© ETA hand2mind®

Name _____

3.

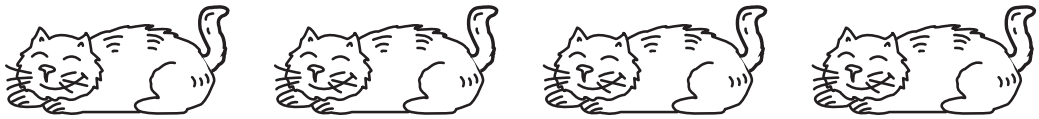

_____

_____

_____

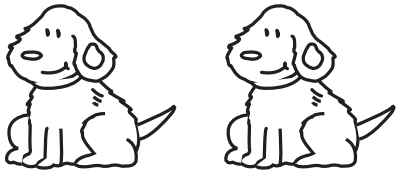

_____

_____

_____

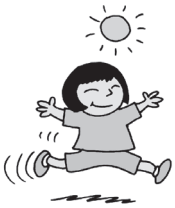

_____

_____

_____

4.

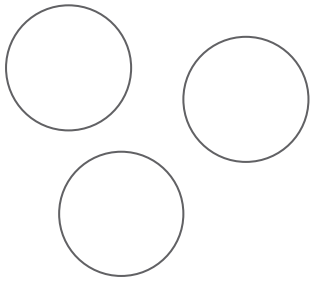

0 1 2

5.

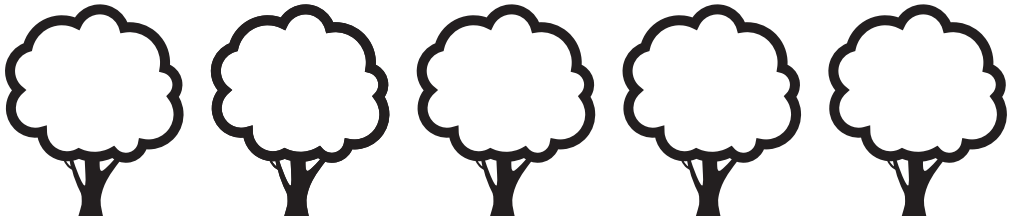

3 4 5

Directions

3. How many cats do you see? Write the number that tells how many cats you see. How many dogs do you see? Write the number. How many children do you see? Write the number. **4.** Look at the picture. There are 3 white counters. How many red counters are there? Circle the number. **5.** Tiffany saw 5 trees at the park. Circle the number that tells how many trees Tiffany saw.

© ETA hand2mind®

Name _____

6. 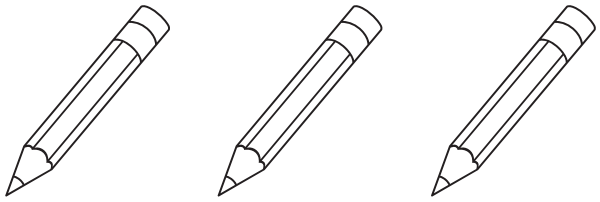

2

3

4

7. 5

8. 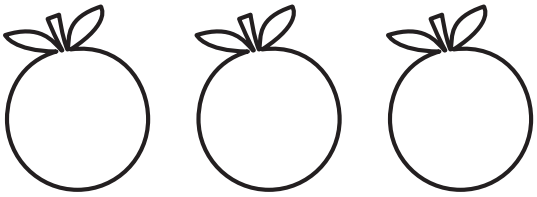

Directions

6. Stan has this many pencils. Circle the number that tells how many pencils Stan has. **7.** Draw a group that matches the number. **8.** Gina has 3 oranges. Draw a picture that shows one more than Gina's oranges.

© ETA hand2mind®

Name _____

9.

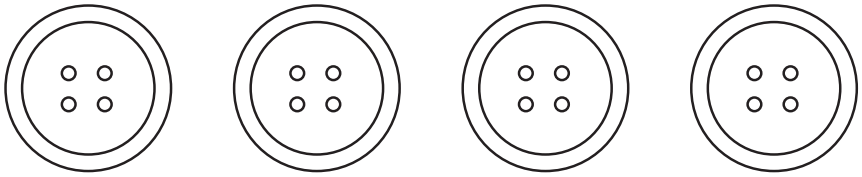

_____ _____

_ _ _ _ _ _

_____ _____

10.

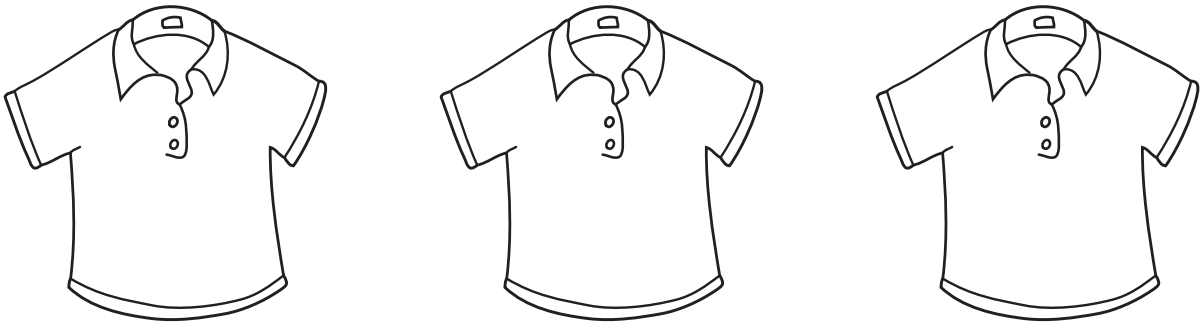

1

2

3

Directions

9. There are 4 buttons. Color some red and some blue. Write the number of red buttons using red color. Write the number of blue buttons using blue color. **10.** Carlos has 3 shirts. One is red, the rest are blue. How many are blue? Circle the number that tells how many are blue.

© ETA hand2mind®