Second Grade

Pre-Assessment Unit 8: Graphs and Data

Name: _____ Date: _____

PRE-ASSESSMENT UNIT 8: GRAPHS AND DATA

CCSS: 2.MD.D.10

TEKS: 2.10 ABCD

Answer the questions about the graph.

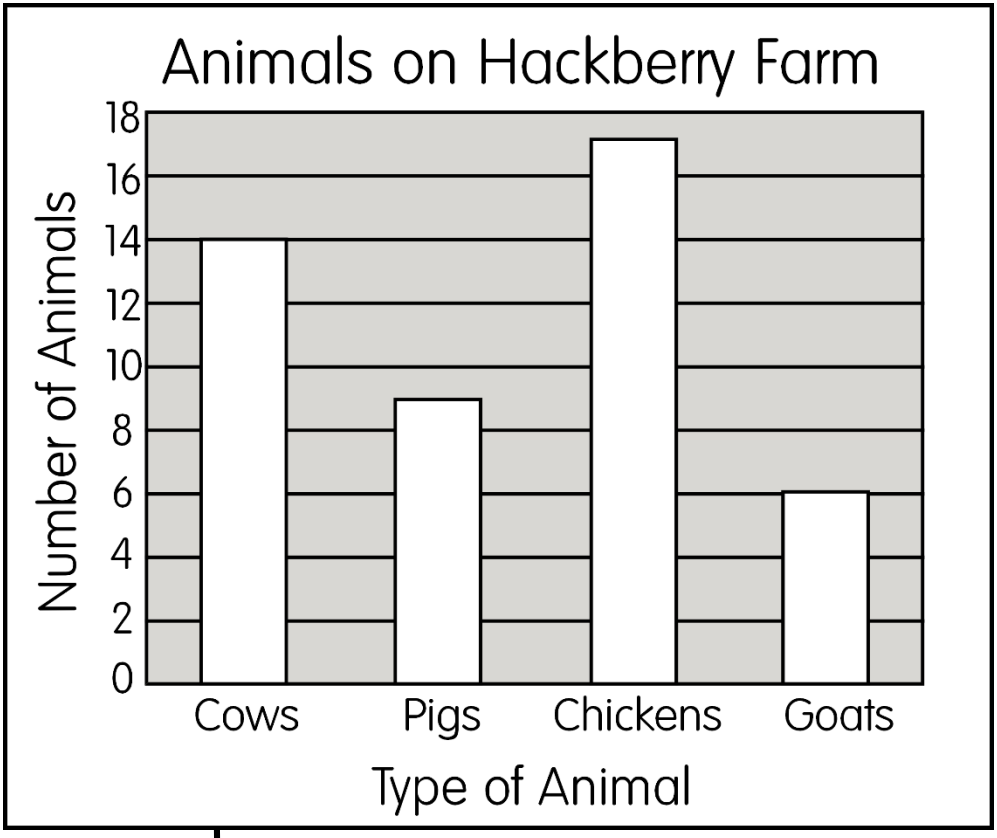

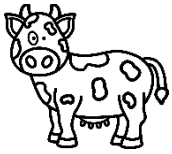

How many? ☐

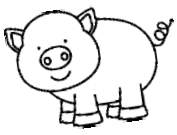

How many? ☐

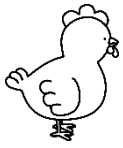

How many? ☐

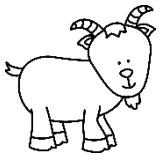

How many? ☐

How many more 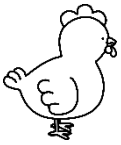 than 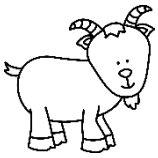 ? ☐

How many fewer 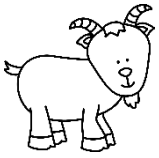 than 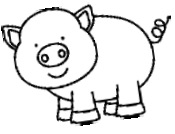 ? ☐

How many more 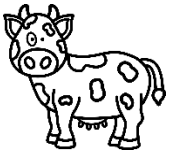 than 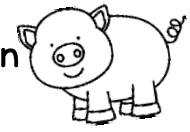 ? ☐

How many fewer 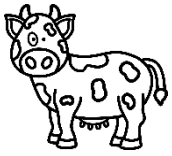 than 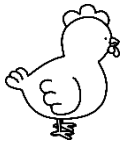 ? ☐

©2019ReaganTunstall

PRE-ASSESSMENT UNIT 8: GRAPHS AND DATA

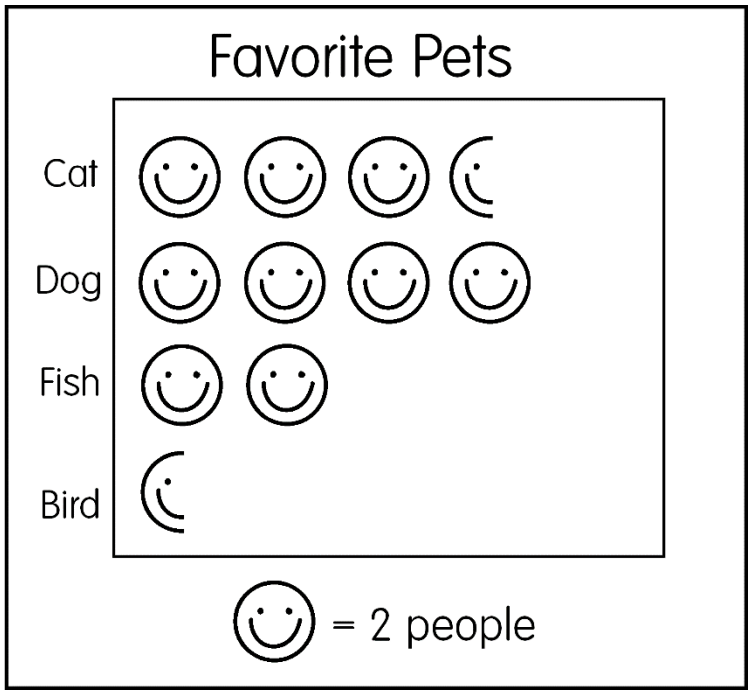

Answer the questions about the graph.

Which pet is the most favorite?

How many fewer students like fish than cats?

_____

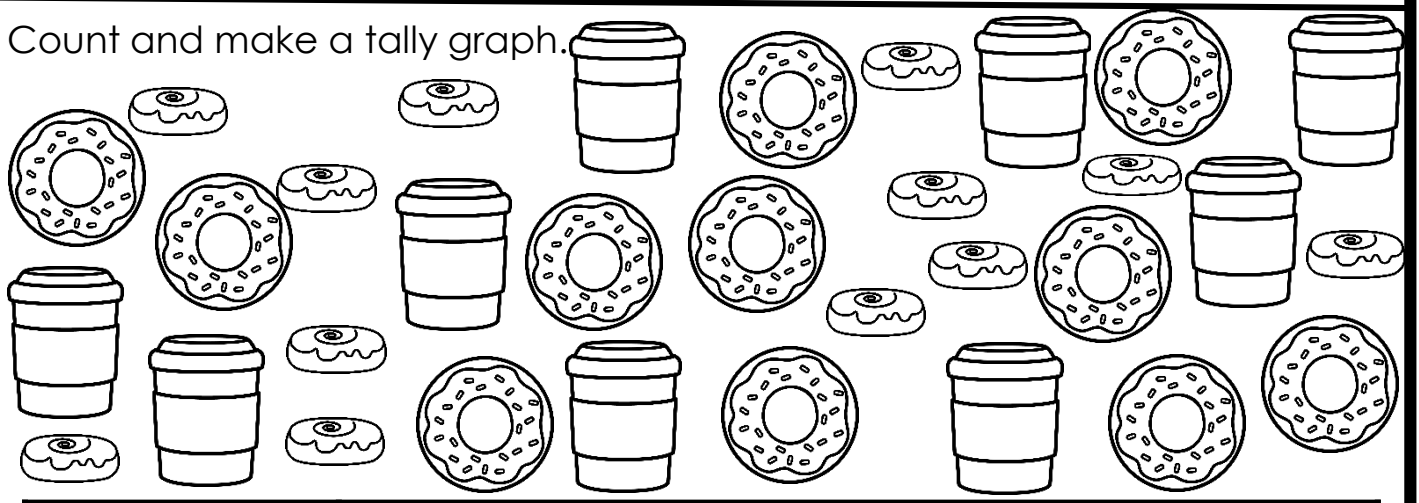

Count and make a tally graph.

coffee	
cinnamon bun	
donut	

©2019ReaganTunstall

PRE-ASSESSMENT UNIT 8: GRAPHS AND DATA

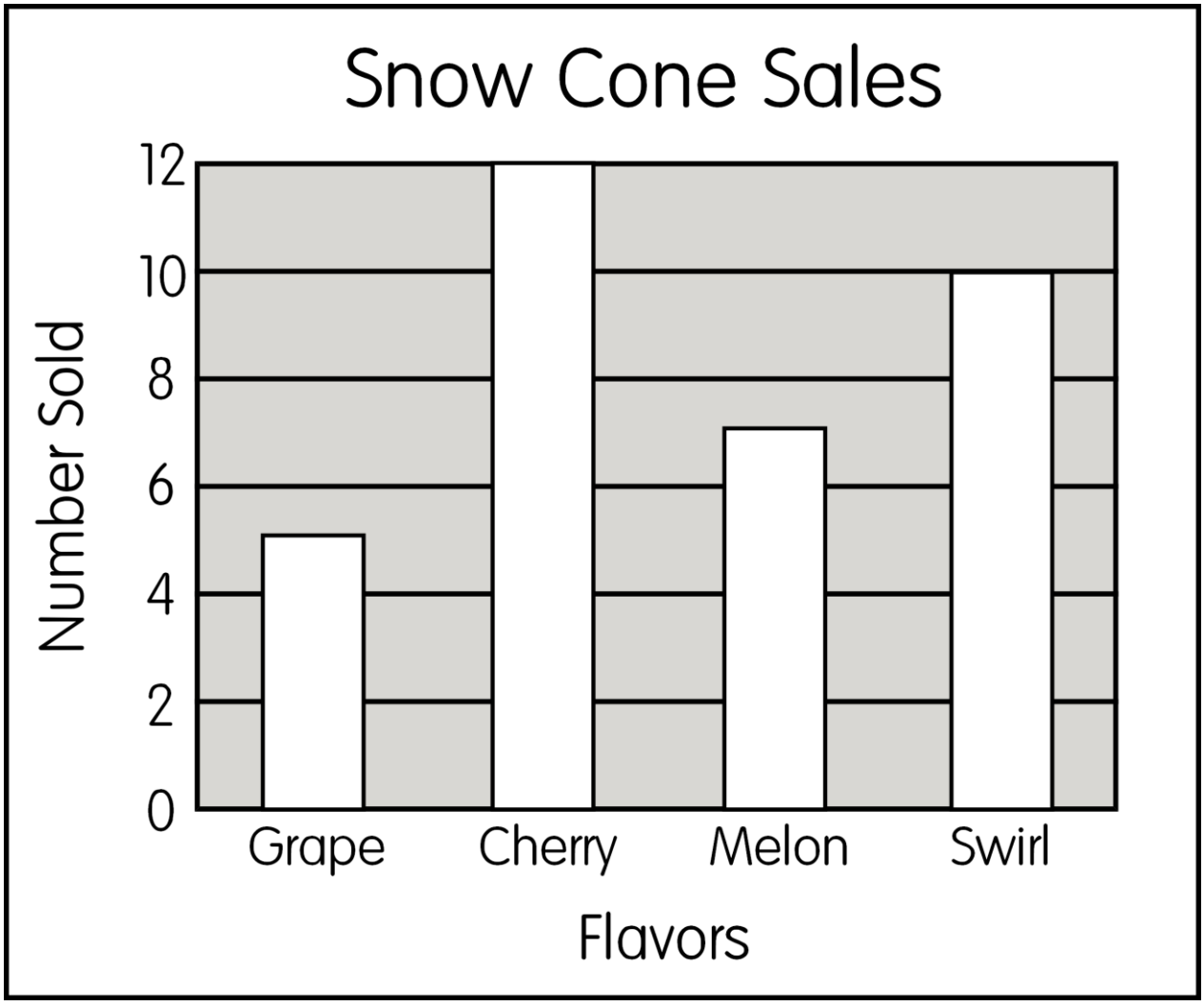

Look at the graph. Answer the questions about the graph.

How many swirl and grape snow cones were sold? _____

Which flavor is the least popular? _____

How many fewer melon snow cones were sold than cherry? _____

©2019ReaganTunstall

Second Grade

Post-Assessment Unit 8: Graphs and Data

Name: _____ Date: _____

POST-ASSESSMENT UNIT 8: GRAPHS AND DATA

CCSS: 2.MD.D.10

TEKS: 2.10 ABCD

Answer the questions about the graph.

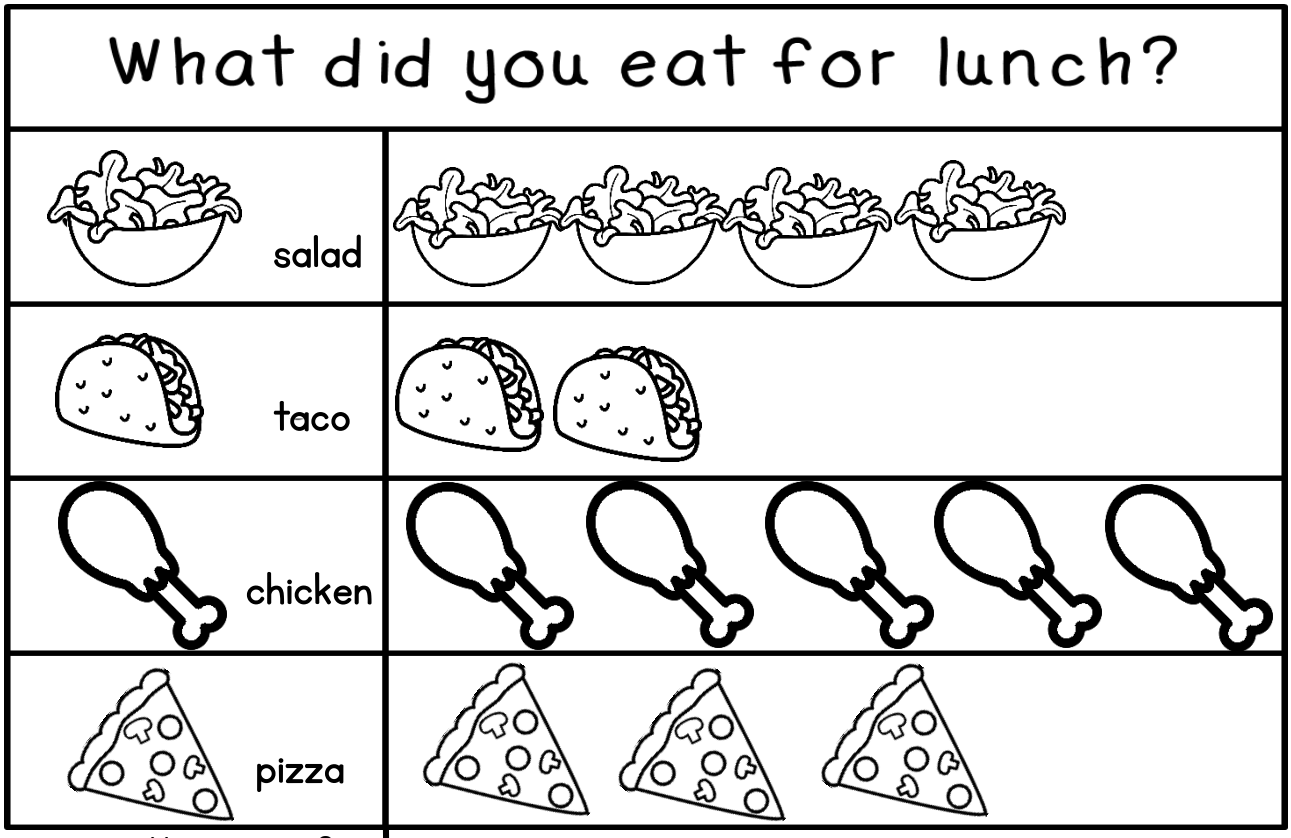

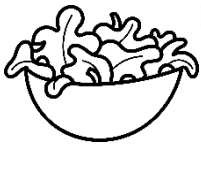

How many? ☐

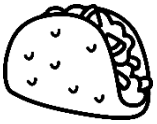

How many? ☐

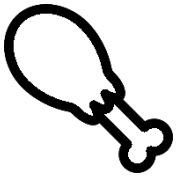

How many? ☐

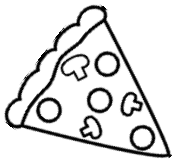

How many? ☐

How many more 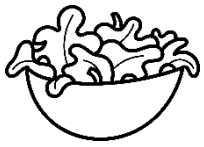 than 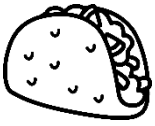 ? ☐

How many more 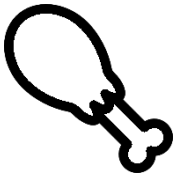 than 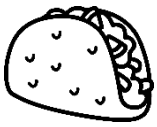 ? ☐

How many more 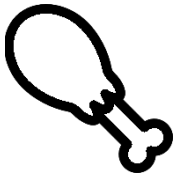 than 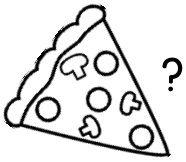 ? ☐

How many more 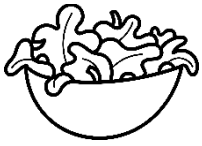 than 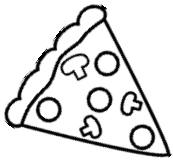 ? ☐

©2019ReaganTunstall

POST-ASSESSMENT UNIT 8: GRAPHS AND DATA

Answer the questions about the graph.

Our Pets

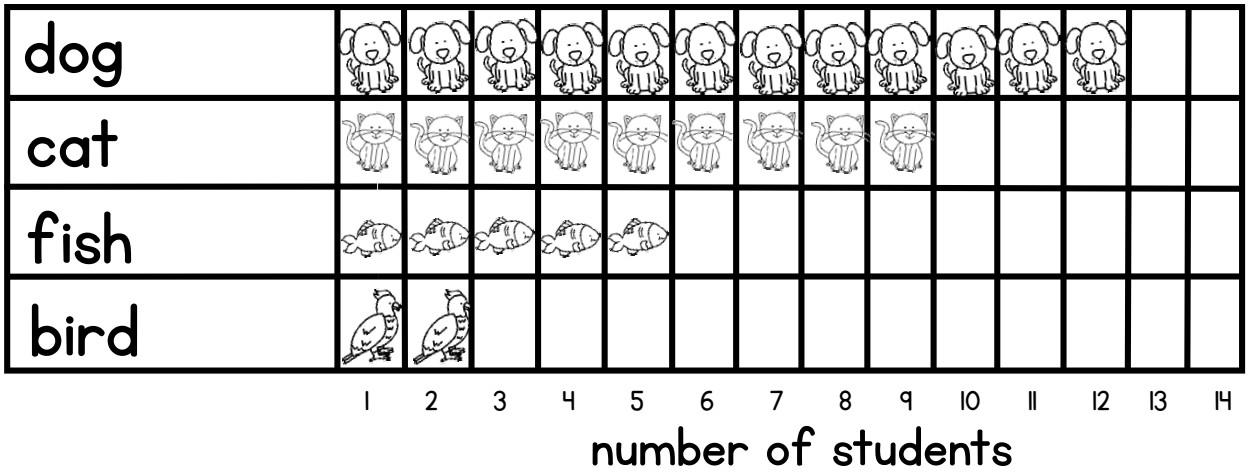

Which one has the greatest? _____

How many more cats than fish? _____

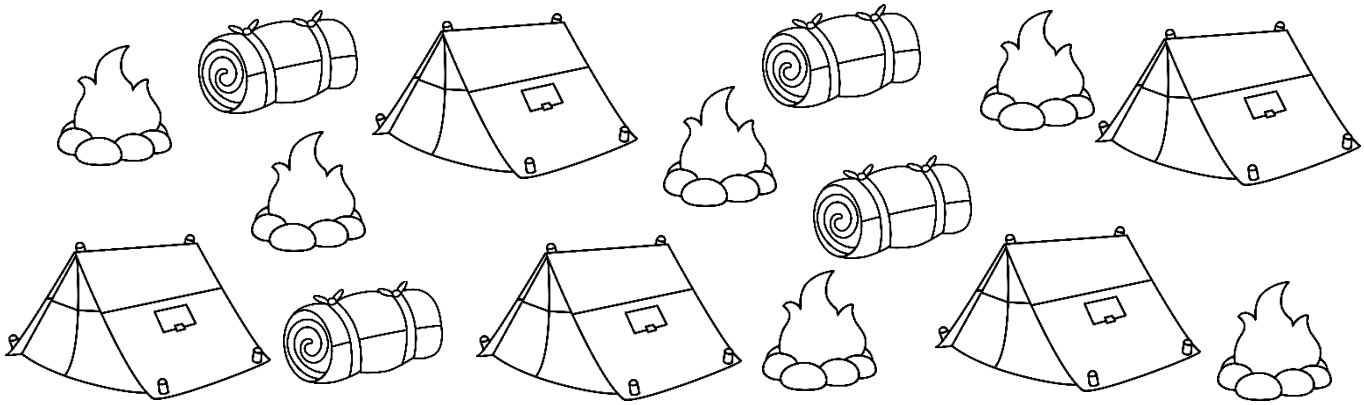

Count and make a graph.

Camp Graph

sleeping bag										
campfire										
tent										

©2019ReaganTunstall

POST-ASSESSMENT UNIT 8: GRAPHS AND DATA

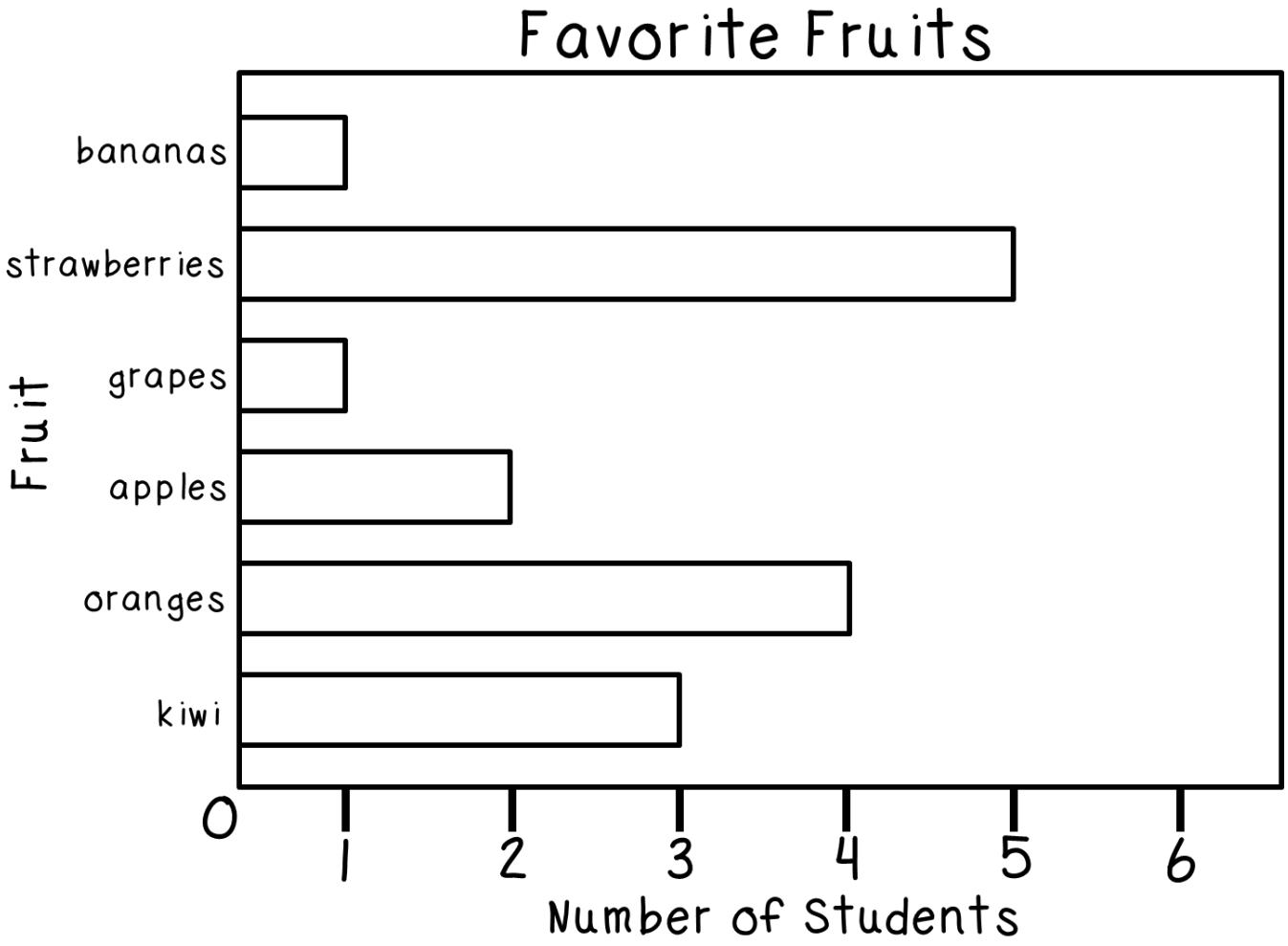

Look at the graph. Answer the questions about the graph.

How many students like strawberries most? _____

Which fruits do students like least? _____

How many more students like oranges than kiwi? _____

©2019ReaganTunstall

Second Grade

Pre-Assessment Unit 8: Graphs and Data

Name: _____ Date: _____

CCSS: 2.MD.D.10

PRE-ASSESSMENT UNIT 8: GRAPHS AND DATA

TEKS: 2.10 BD

CCSS: MATH.CONTENT. 2.MD.D.10
TEKS: 2.10 D

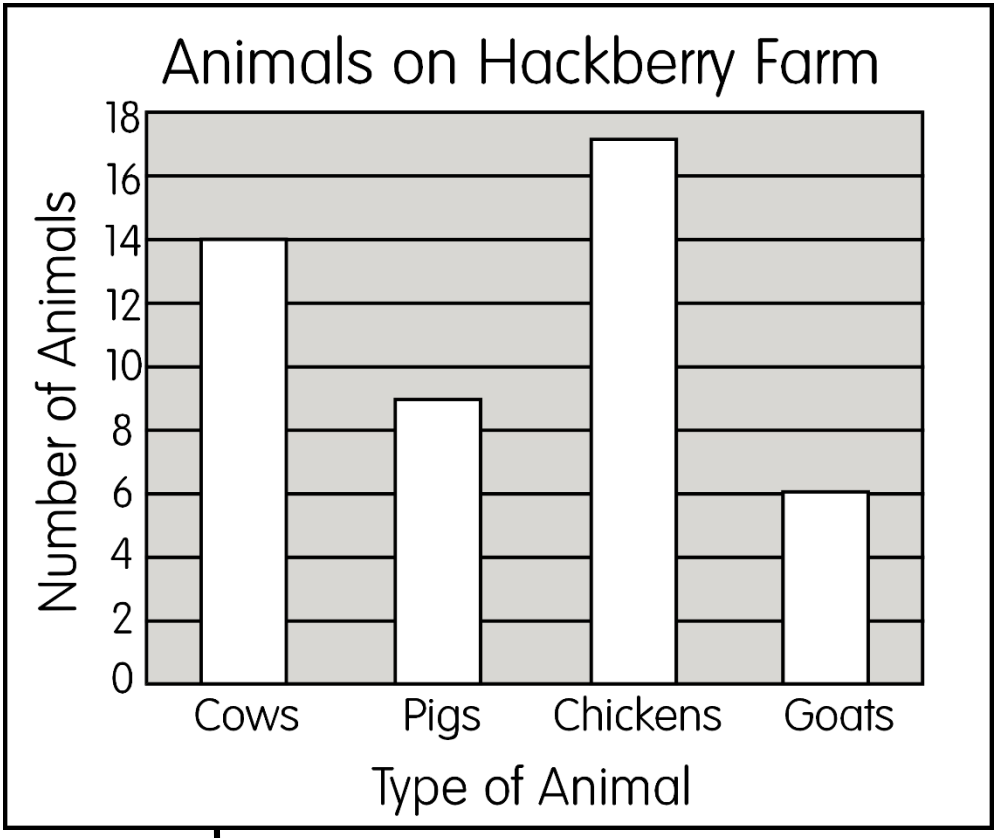

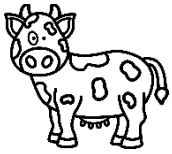

Answer the questions about the graph.

How many?

14

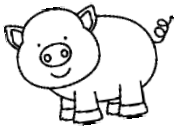

How many?

9

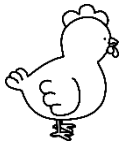

How many?

17

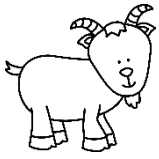

How many?

6

How many more 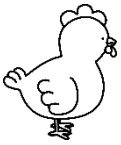 than 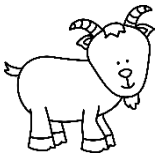 ?

11

How many fewer 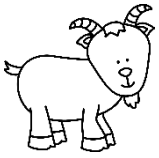 than 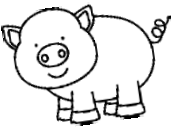 ?

3

How many more 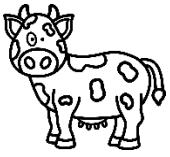 than 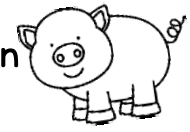 ?

5

How many fewer 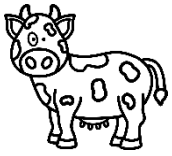 than 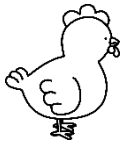 ?

3

©2019ReaganTunstall

PRE-ASSESSMENT UNIT 8: GRAPHS AND DATA

Answer the questions about the graph.

CCSS: MATH.CONTENT. 2.MD.D.10
TEKS: 2.10 D

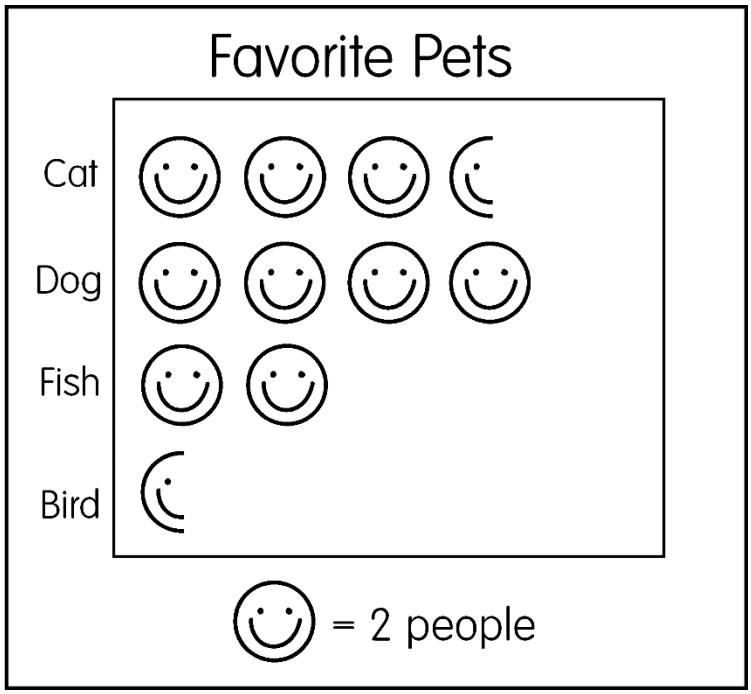

Which pet is the most favorite?

dog

How many fewer students like fish than cats?

3

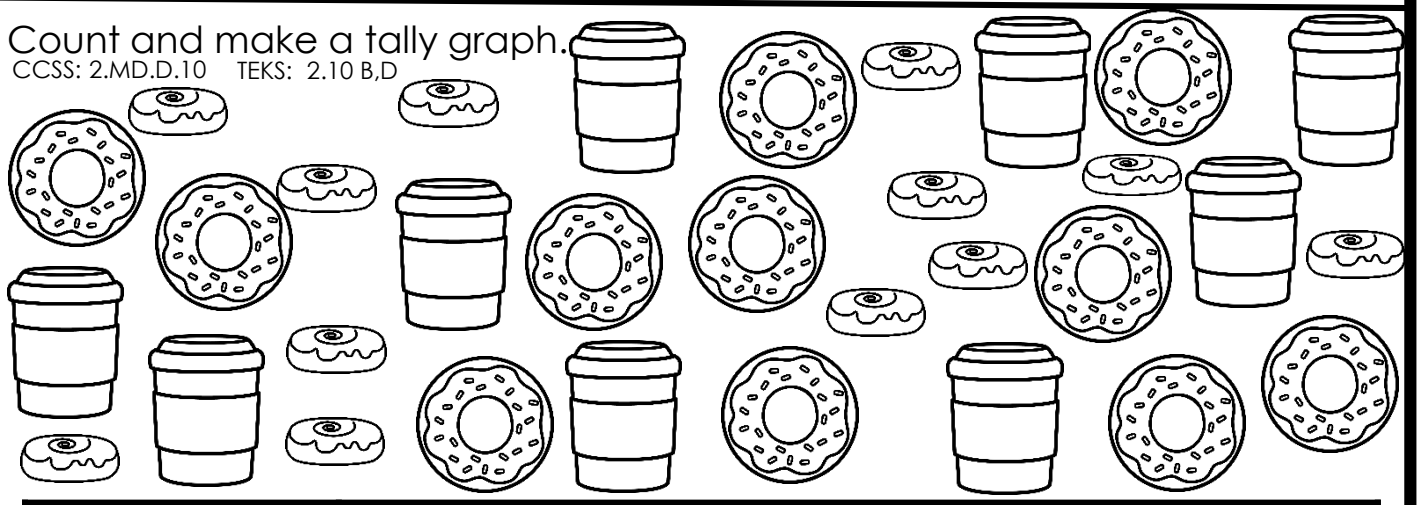

Count and make a tally graph.

CCSS: 2.MD.D.10 TEKS: 2.10 B,D

coffee	
cinnamon bun	
donut	

©2019ReaganTunstall

PRE-ASSESSMENT UNIT 8: GRAPHS AND DATA

CCSS: MATH.CONTENT. 2.MD.D.10
TEKS: 2.10 D

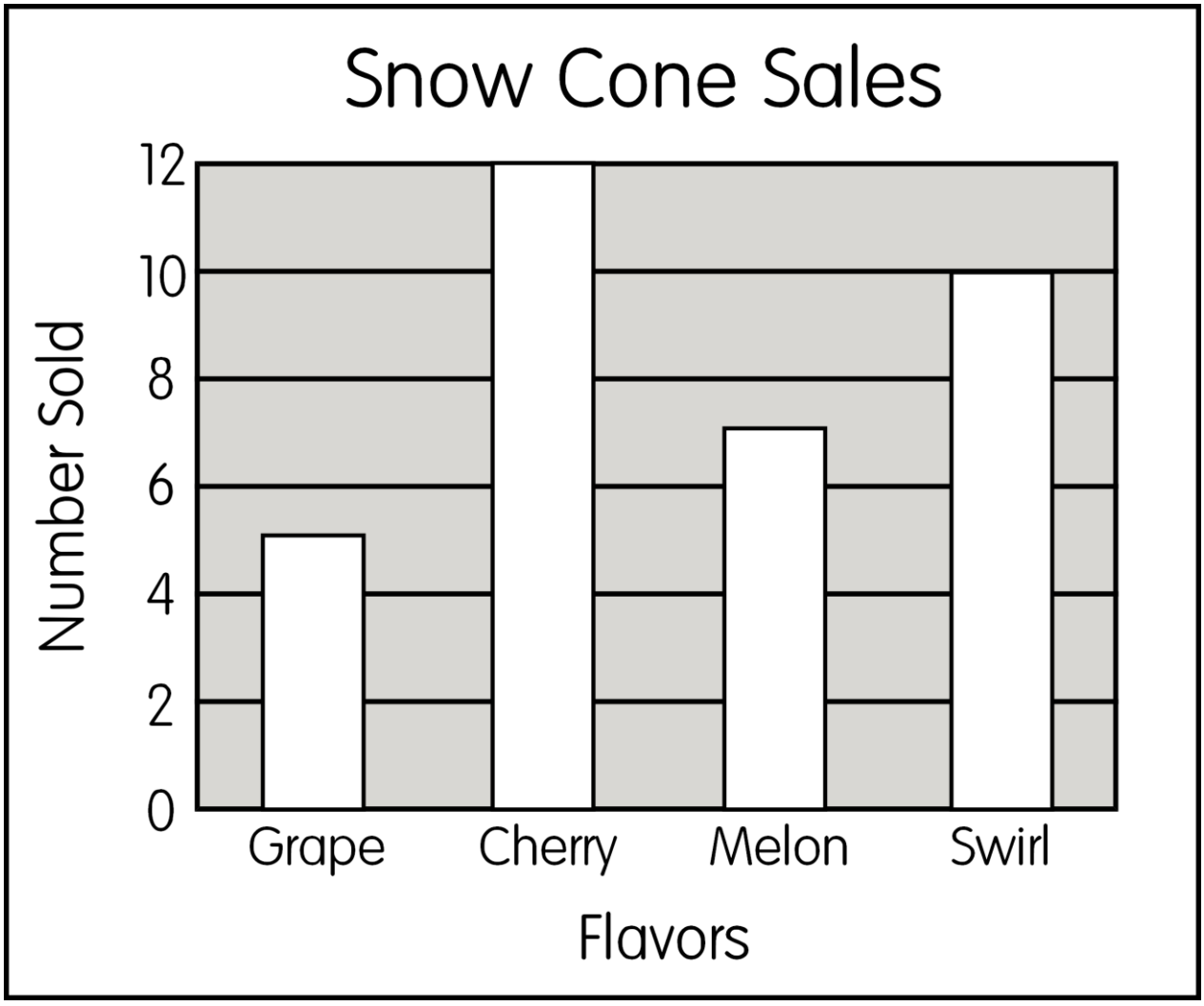

Look at the graph. Answer the questions about the graph.

How many swirl and grape snow cones were sold? 15

Which flavor is the least popular? grape

How many fewer melon snow cones were sold than cherry? 5

©2019ReaganTunstall

Second Grade

Post-Assessment Unit 8: Graphs and Data

Name: _____ Date: _____

CCSS: 2.MD.D.10

POST-ASSESSMENT UNIT 8: GRAPHS AND DATA

TEKS: 2.10 ABCD

Answer the questions about the graph.

CCSS: MATH.CONTENT. 2.MD.D.10
TEKS: 2.10 D

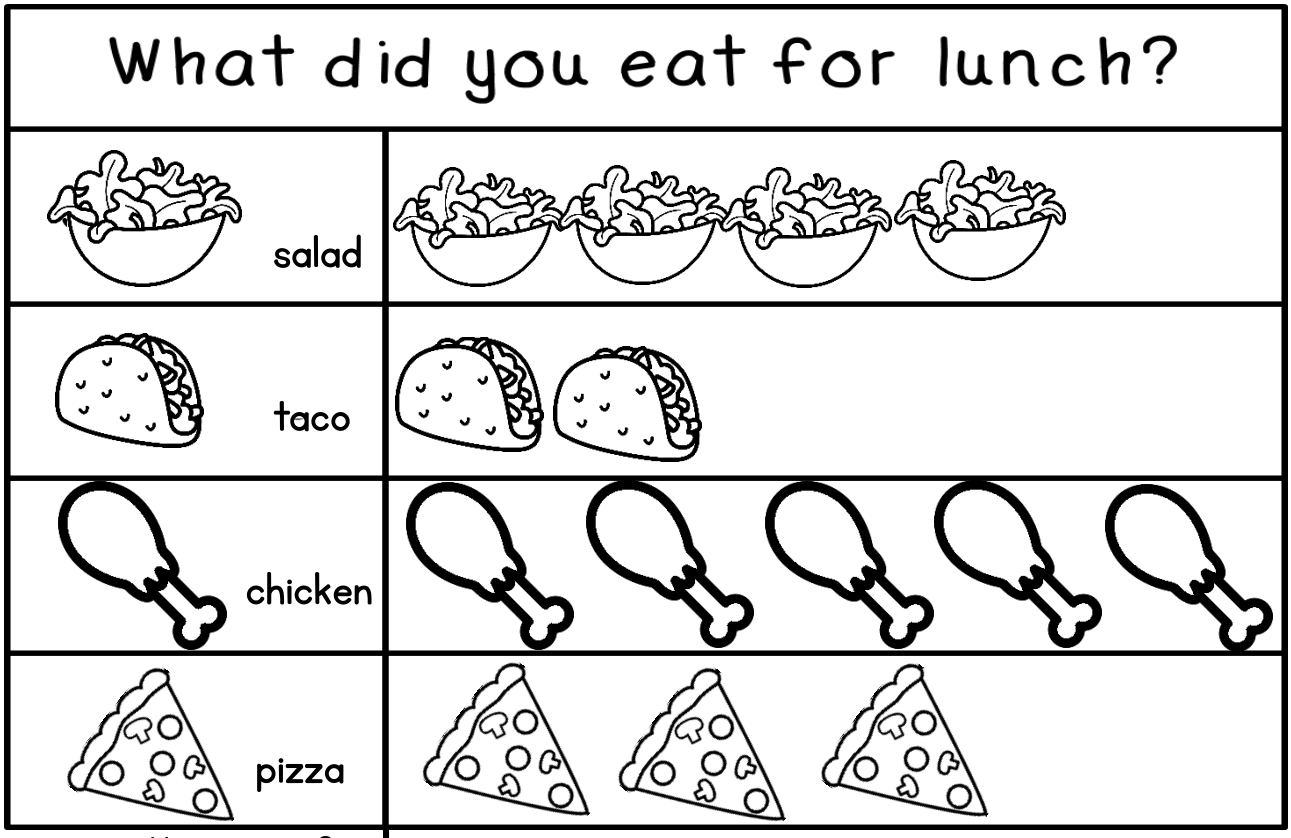

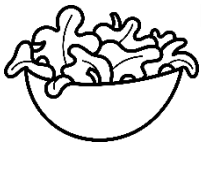

How many?

4

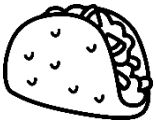

How many?

2

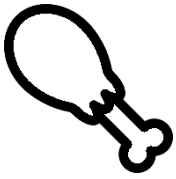

How many?

5

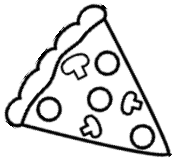

How many?

3

How many more 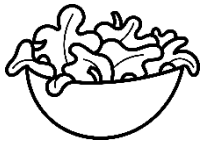 than 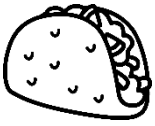 ?

2

How many more 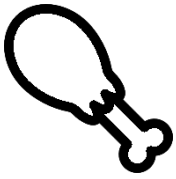 than 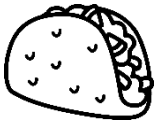 ?

3

How many more 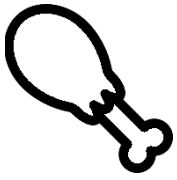 than 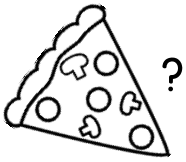 ?

2

How many more 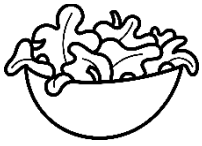 than 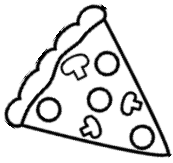 ?

1

©2019ReaganTunstall

POST-ASSESSMENT UNIT 8: GRAPHS AND DATA

Answer the questions about the graph.

CCSS: MATH.CONTENT. 2.MD.D.10
TEKS: 2.10 D

Our Pets

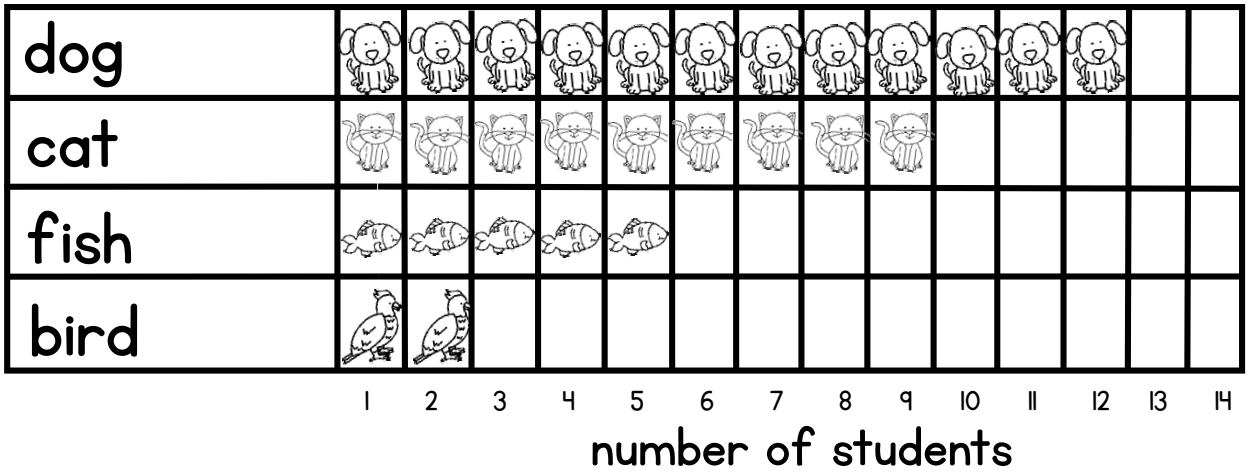

Which one has the greatest? dog

How many more cats than fish? 4

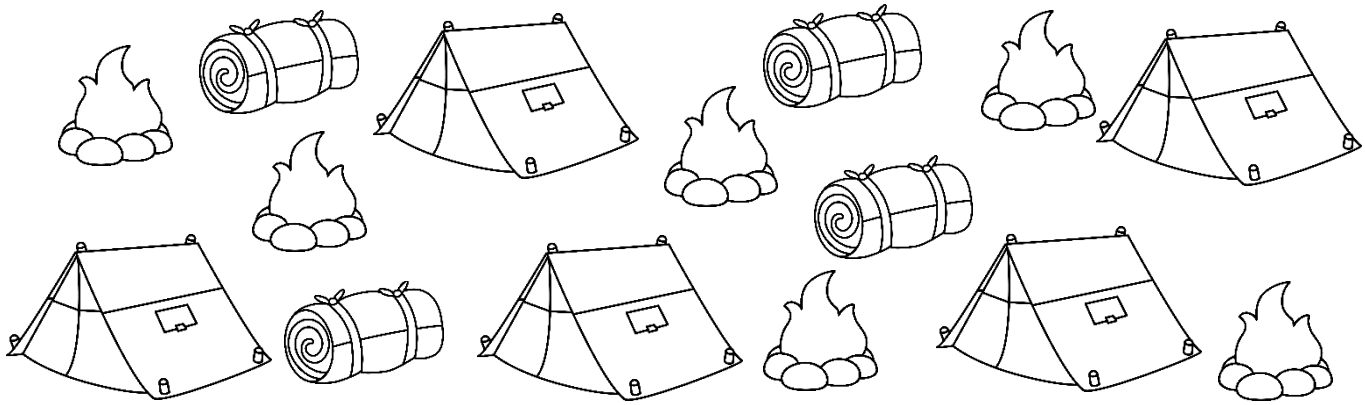

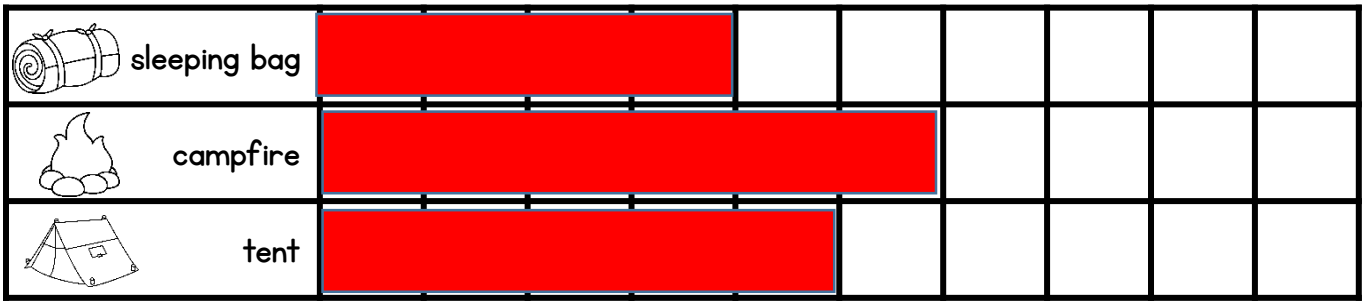

Count and make a graph.
CCSS: 2.MD.D.10 TEKS: 2.10 B,D

Camp Graph

©2019ReaganTunstall

POST-ASSESSMENT UNIT 8: GRAPHS AND DATA

CCSS: MATH.CONTENT. 2.MD.D.10
TEKS: 2.10 D

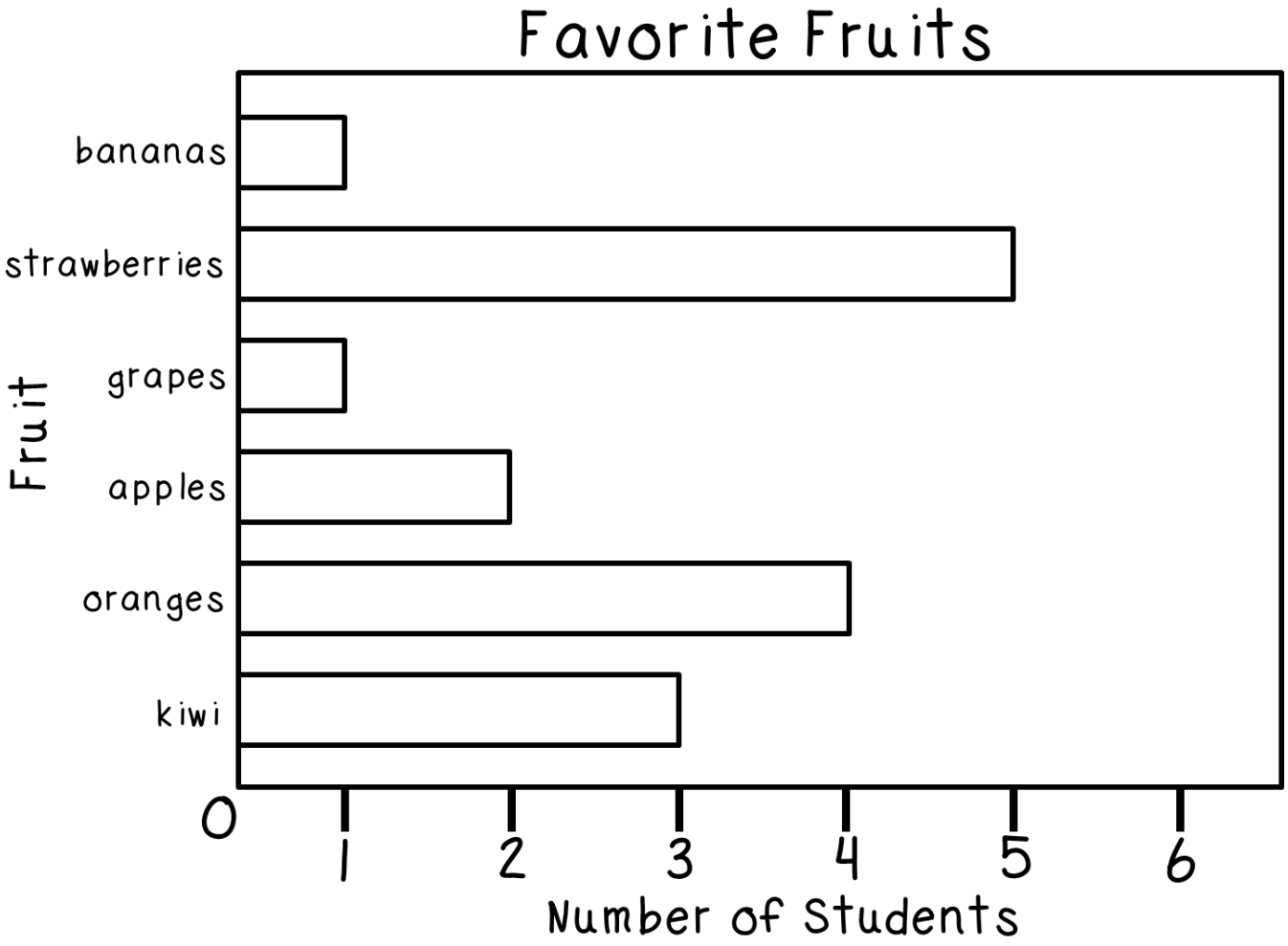

Look at the graph. Answer the questions about the graph.

How many students like strawberries most? 5

Which fruits do students like least? grapes, bananas

How many more students like oranges than kiwi? 1

©2019ReaganTunstall