Garden Puzzle

An activity for 1 person

★☆☆ 2

Use multiplication and division to solve word problems.

Materials

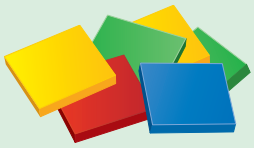

Color Tiles

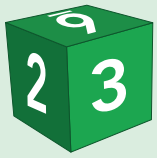

Number Cube

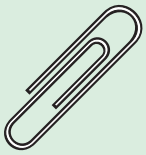

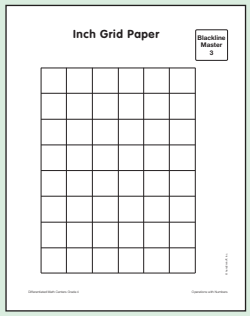

Blackline Master #3

What to Do

1. Spin the spinner to see how many plants ( ) to put in each row.
2.

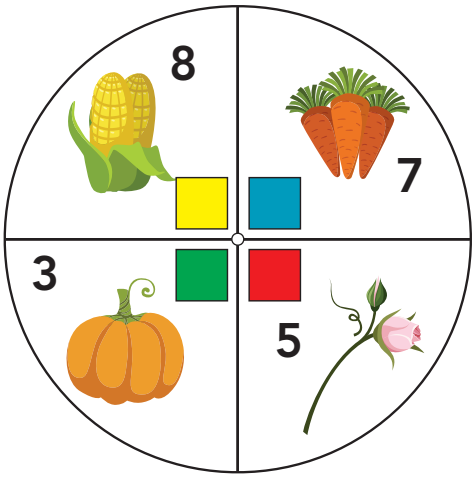

Toss the 2 3 to see how many rows of that plant to make.

I spun the rose plant, which has 5. I tossed 6.

3.

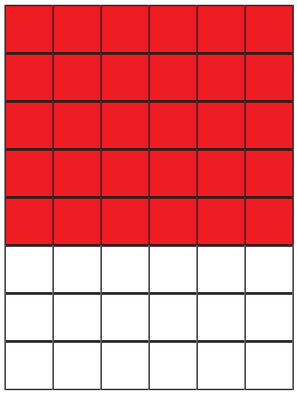

Build your garden plot with tiles.

   I'm planting 5 roses in each row.

   I have 6 rows to plant.

4. Model your garden plot on Inch Grid Paper.
5. Write a multiplication sentence.

   5 × 6 = 30 rose plants in all

Show Your Work

6.

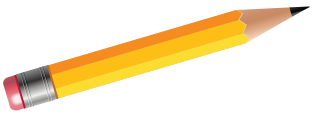

Repeat Steps 1–5 three more times.

Make a garden. Plant 4 rows with 6 roses in each row. Make another garden. Plant 6 rows with 4 roses in each row. How many roses are in each garden? Why is the answer the same?

© hand2mind®, Inc.

Skill Practice

Solve each word problem.

1.

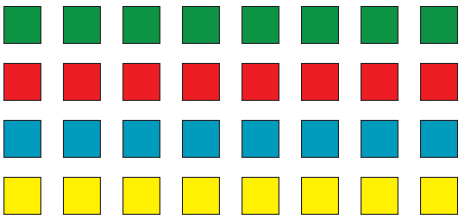

Emily planted 4 rows of carrots. Each row had 8 carrots. How many carrots in all?

_____

2.

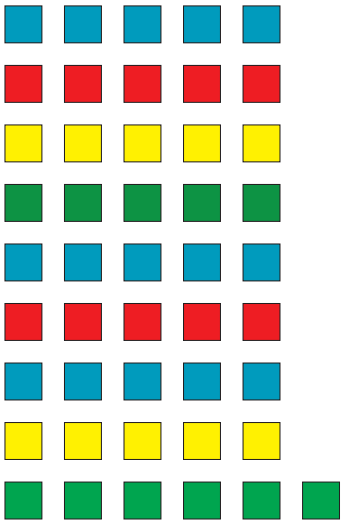

Steven planted 9 tomato plants. 8 of the plants had 5 tomatoes and the other plant had 6 tomatoes. How many tomatoes in all?

_____

3.

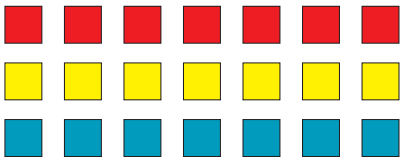

Raj planted 3 rows of watermelon plants. Each row had 7 plants. Four of the plants did not survive the summer. How many watermelon plants were left?

_____

4.

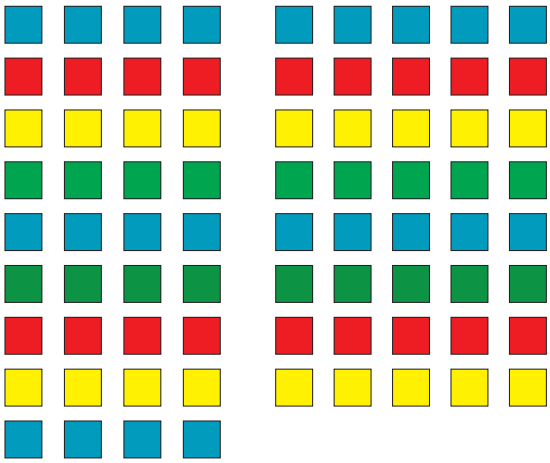

Paula planted 9 rows of lettuce plants with 4 plants in each row. Darlene planted 8 rows of lettuce plants with 5 in each row. How many more lettuce plants did Darlene plant than Paula?

_____