Name: _____ Date: _____

Placement Test for
Primary Mathematics 1B

1. Count. Write the numbers and words. [4]

(a)

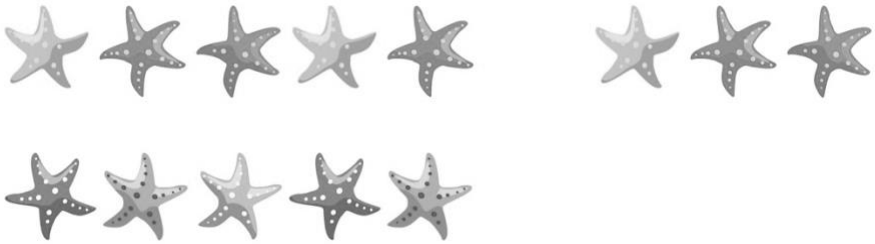

Number _____

Word _____

(b)

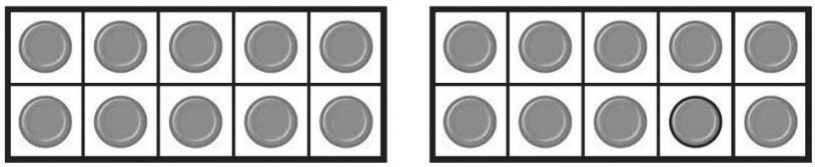

Number _____

Word _____

2. Fill in the blanks. [2]

© 2022 Marshall Cavendish Education Pte Ltd

(a) 10 and _____ make 16.

(b) 20 is _____ and 10.

3. Write **<**, **=**, or **>**. [3]

(a) 17 ◯ 9

(b) 14 ◯ 18

(c) 12 ◯ 10 and 2

4.

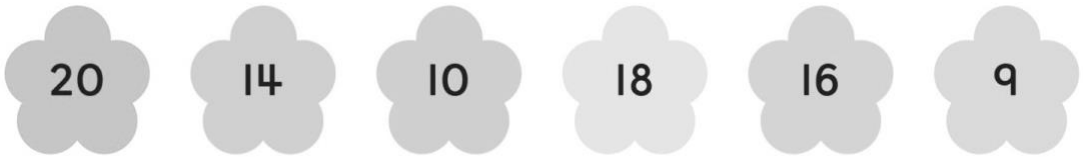

What could be the missing number? [2]

Circle all the possible numbers.

_____ < 15

© 2022 Marshall Cavendish Education Pte Ltd

5.

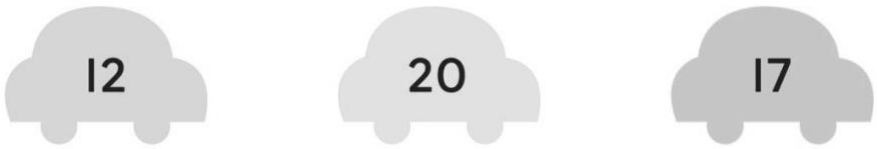

Order the numbers from greatest to least. [2]

_____, _____, _____

greatest least

6. Fill in the blanks. [2]

(a) 1 more than 6 is _____.

(b) _____ is 1 less than 9.

7. Write the missing numbers. [4]

(a)

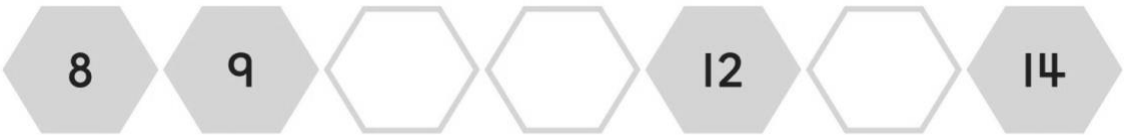

(b)

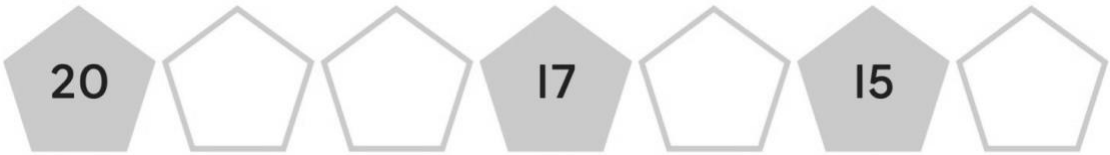

© 2022 Marshall Cavendish Education Pte Ltd

8. Add. [2]

(a) 16 + 3 = _____ (b) 6 + 7 = _____

9. Subtract. [2]

(a) 18 − 3 = _____ (b) 12 − 8 = _____

10.

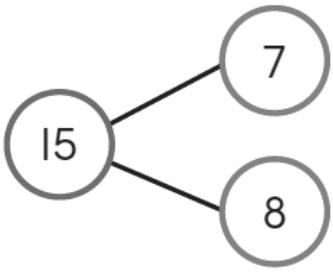

Complete the fact family. [4]

7 + _____ = 15

15 − 7 = _____

_____ + _____ = _____

_____ − _____ = _____

11. Fill in the blanks. [2]

12 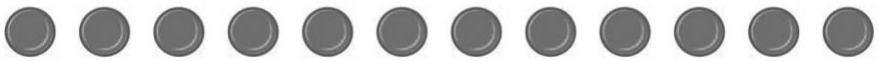

7 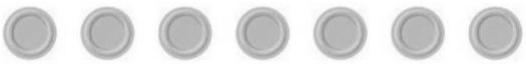

_____ is less than _____.

12.

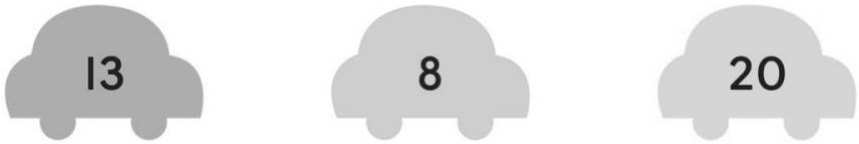

Fill in the blanks. [3]

© 2022 Marshall Cavendish Education Pte Ltd

(a) _____ is the greatest number.

(b) _____ is the least number.

(c) Order the numbers from greatest to least.

_____, _____, _____

greatest least

13.

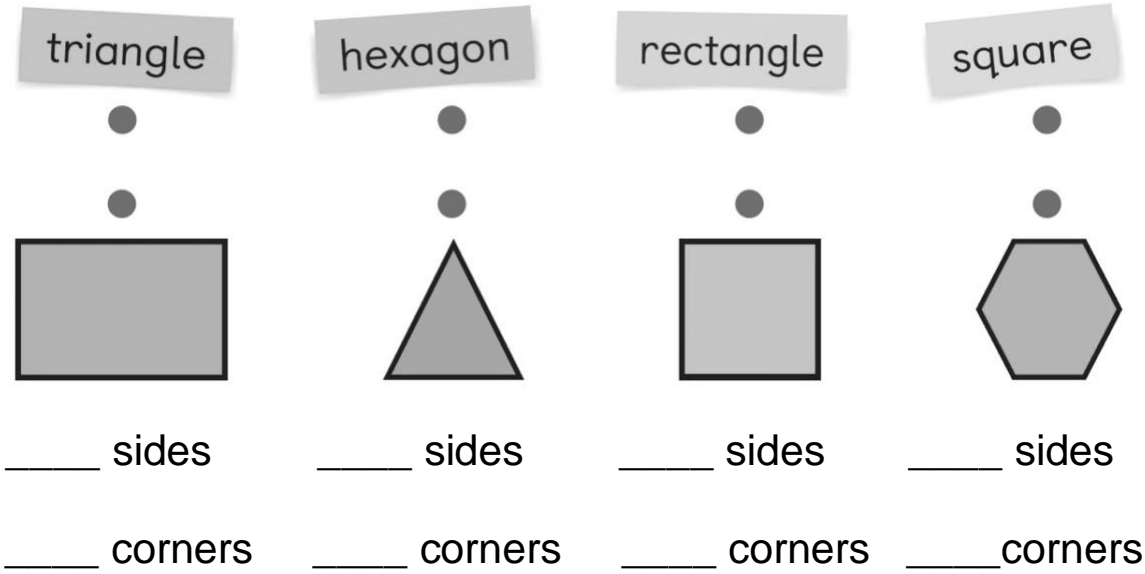

Match.

Fill in the blanks. [4]

© 2022 Marshall Cavendish Education Pte Ltd

14.

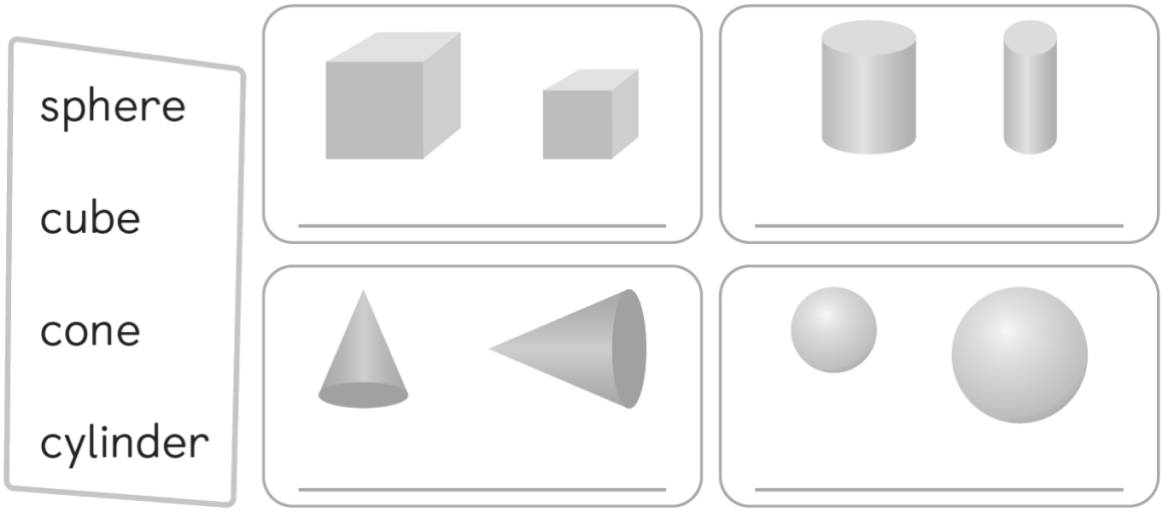

Fill in the blanks. [4]

15. Fill in the blanks. [3]

(a) 1 more than 4 is _____.

(b) 1 less than 12 is _____.

(c) _____ is 1 more than 8.

© 2022 Marshall Cavendish Education Pte Ltd

16.

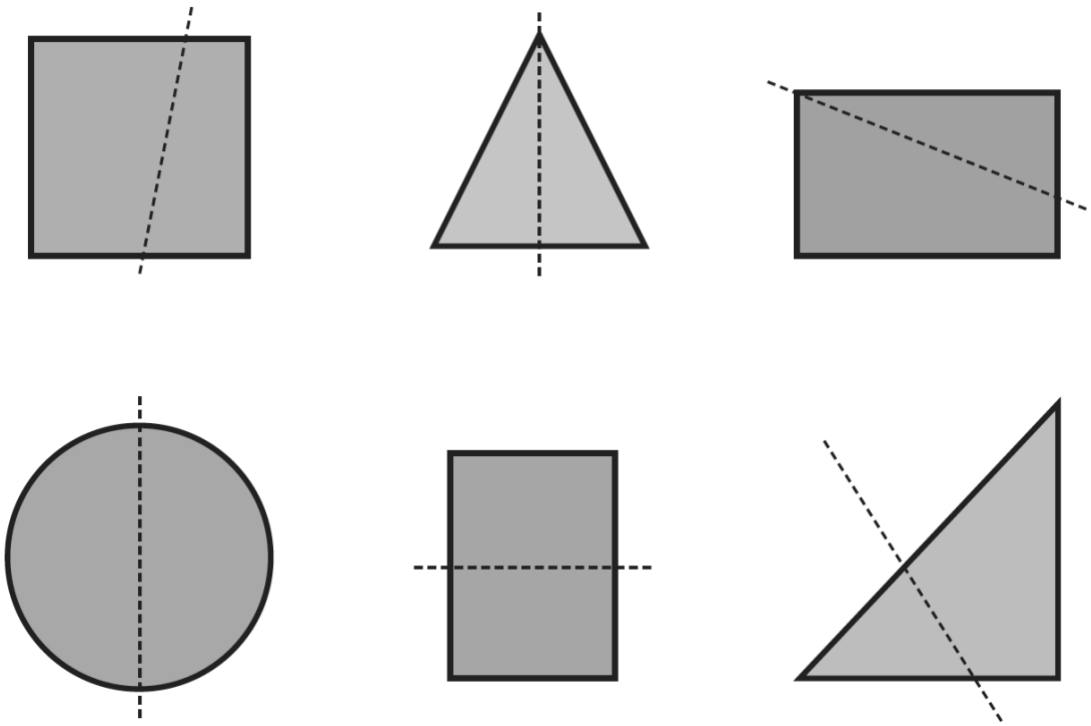

Circle the shapes that show halves. [3]

© 2022 Marshall Cavendish Education Pte Ltd

Answer Key

1. (a) 13, thirteen
   (b) 20, twenty
2. (a) 6 (b) 10
3. (a) > (b) < (c) =
4.

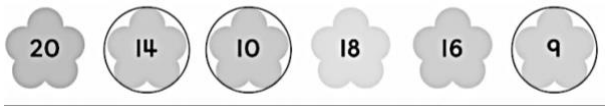

5. 20, 17, 12
6. (a) 7 (b) 8
7. (a) 10, 11, 13
   (b) 19, 18, 16, 14
8. (a) 19 (b) 13
9. (a) 15 (b) 4
10. 8
    8
    8, 7, 15
    15, 8, 7
11. 7, 12
12. (a) 20 (b) 8
    (c) 20, 13, 8
13.

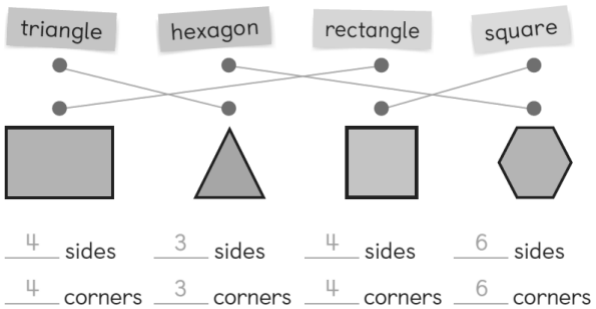

© 2022 Marshall Cavendish Education Pte Ltd

14. cube, cylinder

cone, sphere

15. (a) 5

(b) 11

(c) 9

16.

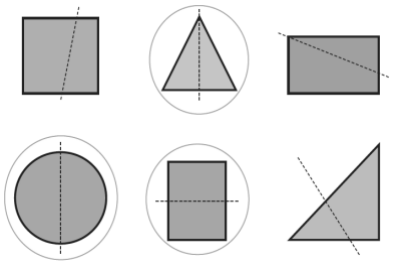

© 2022 Marshall Cavendish Education Pte Ltd